GUIDED NOTES – 3.2 DOMAIN AND RANGE

LEARNING OBJECTIVES

In this section, you will:

- Find the domain of a function defined by an equation.
- Graph a piecewise-defined function.

FINDING THE DOMAIN OF A FUNCTION DEFINED BY AN EQUATION

- As a review, write the 4 conventions of interval notation as described in your textbook:

  1.

  2.

  3.

  4.

Try It: Read Example 1 in the text, then answer the following.

Find the domain of the function: $\{(-5,4),(0,0),(5,-4),(10,-8),(1,-12)\}$

- Write the 3-step process for finding the domain, given a function written in equation form.

  1.

  2.

  3.

© UTSA Math Matters 2017

Try It: Read Example 2 in the text, then answer the following.

Find the domain of the function: $f(x) = 5 - x + x^3$.

- Write the 3-step process for finding the domain, given a function written in equation form that includes a fraction.

  1.

  2.

  3.

Try It: Read Example 3 in the text, then answer the following.

Find the domain of the function $f(x) = \frac{1+4x}{2x-1}$.

- Write out the 3-step process for finding the domain, given a function written in equation form including an even root.

  1.

  2.

  3.

© UTSA Math Matters 2017

Try It: Read Example 4 in the text, then answer the following.

Find the domain of the function $f(x) = \sqrt{5 + 2x}$.

USING NOTATIONS TO SPECIFY DOMAIN AND RANGE

Study Figure 5 in your textbook section which compares inequality, set-builder, and interval notation.

	Inequality Notation	**Set-Builder Notation**	**Interval Notation**
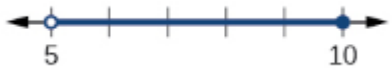	$5 < h \leq 10$		
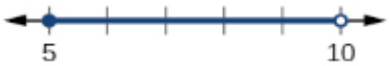			$[5, 10)$
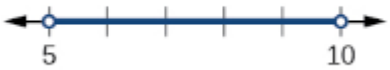	$5 < h < 10$	$\{ h \mid 5 < h < 10 \}$	
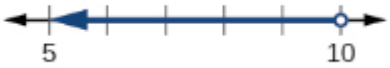		$\{ h \mid h < 10 \}$	$(-\infty, 10)$
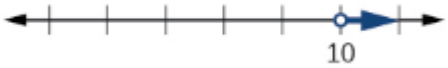			$[10, \infty)$
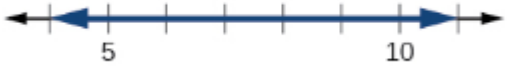	All real numbers		

- Write out the 4-step process for describing the set of values using interval notation, given a line graph.

  1.

  2.

  3.

  4.

© UTSA Math Matters 2017

Try It: Read Example 5 in the text, then answer the following.

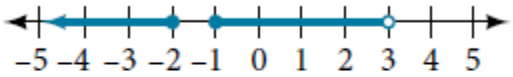

Figure 7

Given this figure, specify the graphed set in

a. words

b. set-builder notation

c. interval notation

FINDING DOMAIN AND RANGE FROM GRAPHS

Try It: Read Examples 6 and 7 in the text, then answer the following.

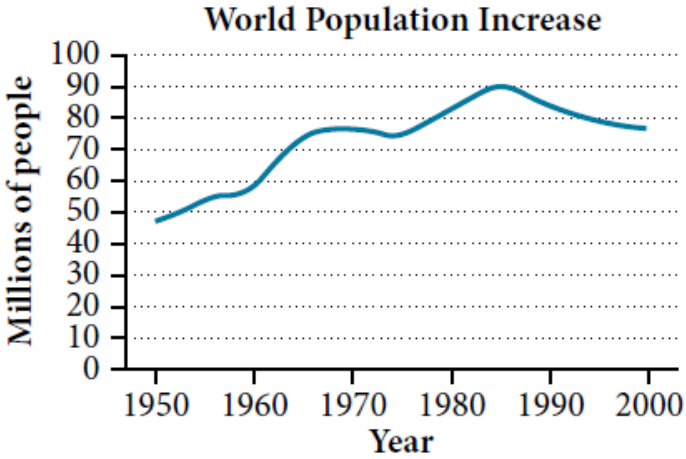

Figure 12

Given **Figure 12**, identify the domain and range using interval notation.

Homework: *You should now be ready to attempt problem 7-11 in "Homework – Section 3.1" on WeBWorK.*

© UTSA Math Matters 2017

FINDING DOMAINS AND RANGES OF THE TOOLKIT FUNCTIONS

Study the table in your textbook section under "Finding Domains and Ranges of the Toolkit Functions".

- Fill in the domains and ranges of the toolkit functions, using interval notation.

TOOLKIT FUNCTIONS		
Name	**Domain**	**Range**
Constant		
Identity		
Absolute Value		
Quadratic		
Cubic		
Reciprocal		
Reciprocal Squared		
Square Root		
Cube Root		

© UTSA Math Matters 2017

- Write out the 4-step process for determining the domain and range, given the formula for a function.

    1.

    2.

    3.

    4.

Try It: Read Examples 8, 9, and 10 in the text, then answer the following.

Find the domain and range of $f(x) = -\sqrt{2-x}$.

Homework: *You should now be ready to attempt problems 1-3 in "Homework – Section 3.2" on WeBWorK.*

<u>GRAPHING PIECEWISE-DEFINED FUNCIONS</u>

Study the box in your textbook section titled "piecewise function."

- State the definition of a piecewise function below.

- Write out the 3 step process for writing the formula and identifying the domain for each interval, given a piecewise function.

    1.

    2.

    3.

© UTSA Math Matters 2017